Message from Donna Watts, Coordinator for Mathematics

- The public release items in each grade DO NOT represent the blueprint of the test. You are seeing real items but only a subset of what a student would actually experience on the test itself.
- The PDF may LOOK like an actual test, however, it only contains LESS THAN 20 ITEMS in any grade, which is SIGNIFICANTLY LESS than the number of items a student actually answers to determine his/her score.
- While these items were used with students, remember objectives can and WILL be assessed in a variety of ways. With this released item, you are seeing only ONE way to assess that objective.
- We are planning to add answers, student responses and annotations of student responses along with a link between the objective and the item. As that information is reviewed, it will also be uploaded.

Continue to page 2 MSA Public Release Items →

MSA

MARYLAND SCHOOL ASSESSMENT

MATHEMATICS PUBLIC RELEASE

Release Date: March 2009

GRADE 3

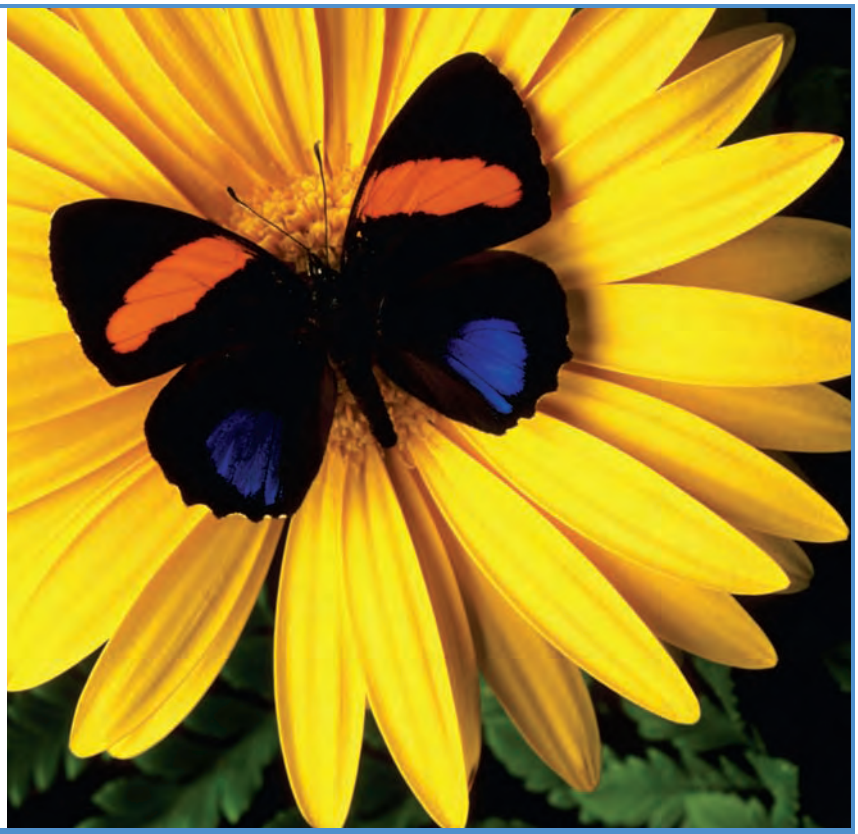

PEARSON

MD09-PR-P3-A

Copyright © 2009 by the Maryland State Department of Education. All rights reserved. Only Maryland educators and citizens may copy and/or download and print this document. Printed in the United States of America.

Message from Donna Watts, Coordinator for Mathematics

- The public release items in each grade DO NOT represent the blueprint of the test. You are seeing real items but only a subset of what a student would actually experience on the test itself.
- The PDF may LOOK like an actual test, however, it only contains LESS THAN 20 ITEMS in any grade, which is SIGNIFICANTLY LESS than the number of items a student actually answers to determine his/her score.
- While these items were used with students, remember objectives can and WILL be assessed in a variety of ways. With this released item, you are seeing only ONE way to assess that objective.
- We are planning to add answers, student responses and annotations of student responses along with a link between the objective and the item. As that information is reviewed, it will also be uploaded.

Continue to Page 2 MSA Public Release Items →

For selected-response questions, you may use the space inside the boxed area or scratch paper for notes and calculations. Be sure to fill in the bubble with your answer.

For constructed-response questions, you may use the space inside the boxed area or scratch paper for notes and calculations. Write your answers on the lines provided. You do not need to use the entire answer space. If you use scratch paper, remember: only what is written inside the boxed area will be scored.

Do not write outside the boxed area for any question.

Copyright © 2009 by the Maryland State Department of Education. All rights reserved. Only Maryland educators and citizens may copy and/or download and print this document. Printed in the United States of America.

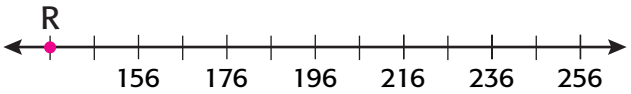

1

What number is shown by point R on this number line?

Ⓐ 116

Ⓑ 126

Ⓒ 136

Ⓓ 146

Copyright © 2009 by the Maryland State Department of Education. All rights reserved. Only Maryland educators and citizens may copy and/or download and print this document. Printed in the United States of America.

2

Which figure is made of exactly two squares and two triangles?

Ⓐ 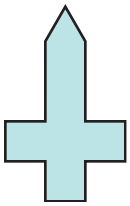

Ⓑ 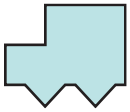

Ⓒ 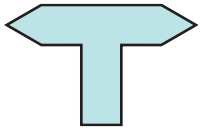

Ⓓ 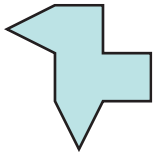

GO ON

Copyright © 2009 by the Maryland State Department of Education. All rights reserved. Only Maryland educators and citizens may copy and/or download and print this document. Printed in the United States of America.

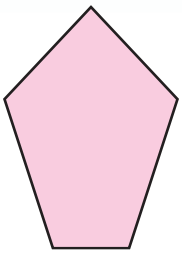

3

Jackie drew this pentagon as the front of a house.

How many lines of symmetry could Jackie draw on this pentagon?

Ⓐ 0

Ⓑ 1

Ⓒ 2

Ⓓ 5

Copyright © 2009 by the Maryland State Department of Education. All rights reserved. Only Maryland educators and citizens may copy and/or download and print this document. Printed in the United States of America.

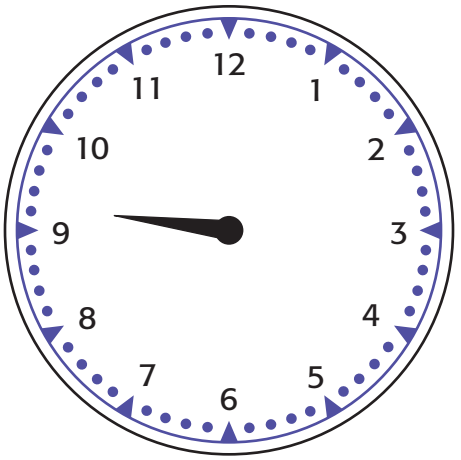

4

A class begins at exactly 9:12 A.M. The hour hand on the clock below has already been drawn for you.

Step A

On the clock, draw the minute hand to show the time the class begins.

Step B

Explain why the minute hand you drew on the clock is correct.
Use what you know about clocks and how to tell time in your explanation.
Use words and/or numbers in your explanation.

GO ON

Copyright © 2009 by the Maryland State Department of Education. All rights reserved. Only Maryland educators and citizens may copy and/or download and print this document. Printed in the United States of America.

5

Jason has 9 square tiles in a bag. The square tiles are the same size. The colors are listed below.

3 red 2 blue 4 yellow

Without looking Jason will reach in the bag and pick one square tile.

What is the likelihood Jason will pick a blue square tile?

Ⓐ most likely

Ⓑ impossible

Ⓒ least likely

Ⓓ equally likely

Copyright © 2009 by the Maryland State Department of Education. All rights reserved. Only Maryland educators and citizens may copy and/or download and print this document. Printed in the United States of America.

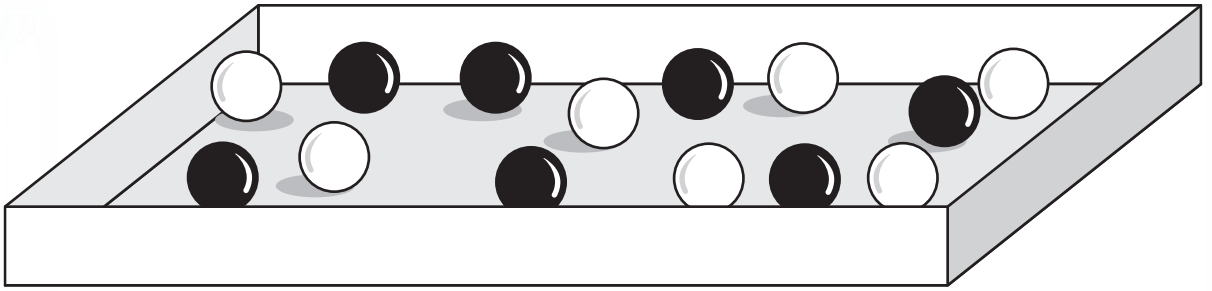

6

Look at this tray of marbles.

Sara closes her eyes and picks one marble.

What is the probability she will pick a black marble?

Ⓐ less likely

Ⓑ more likely

Ⓒ equally likely

Ⓓ impossible

STOP

Copyright © 2009 by the Maryland State Department of Education. All rights reserved. Only Maryland educators and citizens may copy and/or download and print this document. Printed in the United States of America.

For selected-response questions, you may use the space inside the boxed area or scratch paper for notes and calculations. Be sure to fill in the bubble with your answer.

For constructed-response questions, you may use the space inside the boxed area or scratch paper for notes and calculations. Write your answers on the lines provided. You do not need to use the entire answer space. If you use scratch paper, remember: only what is written inside the boxed area will be scored.

Do not write outside the boxed area for any question.

Copyright © 2009 by the Maryland State Department of Education. All rights reserved. Only Maryland educators and citizens may copy and/or download and print this document. Printed in the United States of America.

7

Look at this number sentence.

$$7 + 13 = 6 + 4 + \square$$

What number should go in the box to make the number sentence correct?

Ⓐ 10

Ⓑ 14

Ⓒ 16

Ⓓ 20

Copyright © 2009 by the Maryland State Department of Education. All rights reserved. Only Maryland educators and citizens may copy and/or download and print this document. Printed in the United States of America.

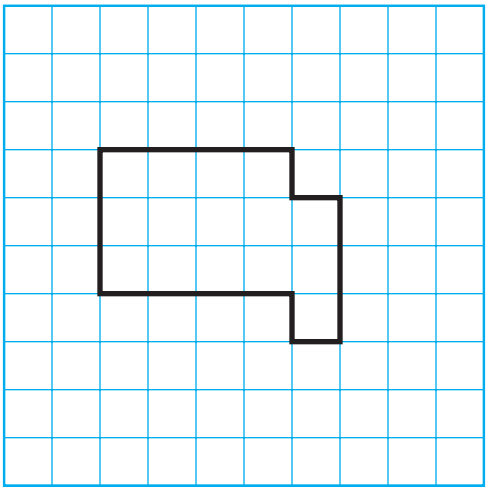

8

Mike wants to build a fence around his garden. The shape of Mike's garden is shown on the grid.

What is the perimeter, in units, of Mike's garden?

Ⓐ 13 units

Ⓑ 15 units

Ⓒ 16 units

Ⓓ 18 units

Copyright © 2009 by the Maryland State Department of Education. All rights reserved. Only Maryland educators and citizens may copy and/or download and print this document. Printed in the United States of America.

9

This pictograph shows how students spend their recess time.

RECESS

Activity	Number of Students
Draw	🧍🧍🧍🧍🧍
Play board games	🧍🧍🧍
Play outside	🧍🧍🧍🧍🧍🧍
Read books	🧍🧍

KEY
🧍 = 2 students

Pedro must change his pictograph to show that a total of 8 students read books during recess.

How many pictures should Pedro add to the last row of his pictograph?

Ⓐ 2

Ⓑ 4

Ⓒ 6

Ⓓ 8

GO ON ▶

Copyright © 2009 by the Maryland State Department of Education. All rights reserved. Only Maryland educators and citizens may copy and/or download and print this document. Printed in the United States of America.

10

This table shows the amount of food a 5-month-old puppy needs each day.

FOOD EACH DAY

Weight of Puppy (in pounds)	Cups of Food
20–30	2–3
30–40	3–4
40–60	4–5
60–80	5–6

If a puppy weighs 47 pounds, how many cups of food does the puppy need each day?

Ⓐ 2–3 cups

Ⓑ 3–4 cups

Ⓒ 4–5 cups

Ⓓ 5–6 cups

Copyright © 2009 by the Maryland State Department of Education. All rights reserved. Only Maryland educators and citizens may copy and/or download and print this document. Printed in the United States of America.

11

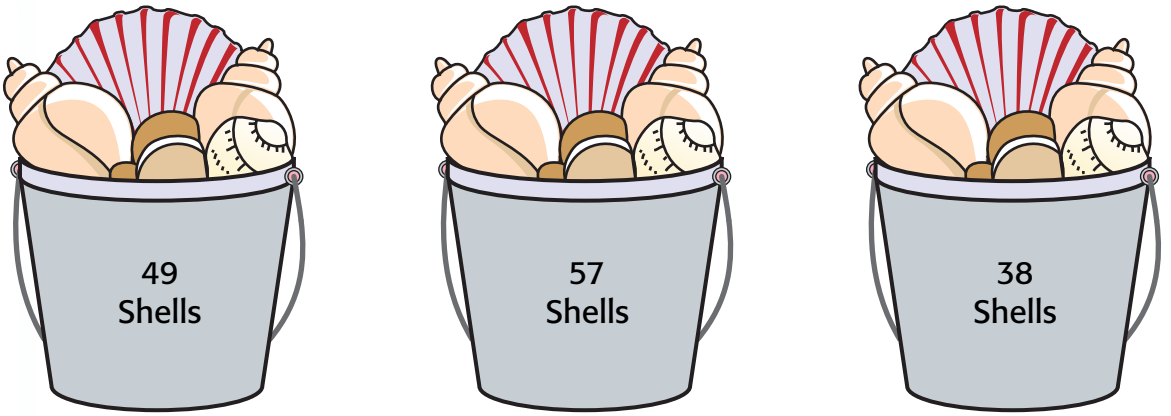

Abbie **Cal** **Ella**

Three friends collected shells at the beach. These pails show the number of shells each friend collected.

How many shells did the three friends collect all together?

Ⓐ 106

Ⓑ 124

Ⓒ 135

Ⓓ 144

Copyright © 2009 by the Maryland State Department of Education. All rights reserved. Only Maryland educators and citizens may copy and/or download and print this document. Printed in the United States of America.

12

Brittany has 15 heart stickers. She put them in 3 equal groups.

Step A

Make a drawing to show how many heart stickers are in each group.

Step B

Brittany wants to put her stickers in 5 equal groups instead of 3 equal groups.
Explain how this would change your drawing.
Use what you know about division in your explanation.
Use words, numbers, and/or symbols in your explanation.

STOP

Copyright © 2009 by the Maryland State Department of Education. All rights reserved. Only Maryland educators and citizens may copy and/or download and print this document. Printed in the United States of America.

Copyright © 2009 by the Maryland State Department of Education. All rights reserved. This document was developed by Pearson under a contract with the Maryland State Department of Education expressly for use by Maryland educators and citizens. Only Maryland educators and citizens may copy and/or download and print this document located online at http://www.mdk12.org/. Any other use or reproduction of this document, in whole or in part, requires prior written approval of the Maryland State Department of Education. Pearson is a trademark, in the U.S. and/or other countries, of Pearson Education, Inc. or its affiliate(s). Portions of this work were previously published. Printed in the United States of America.